My garden in autumn

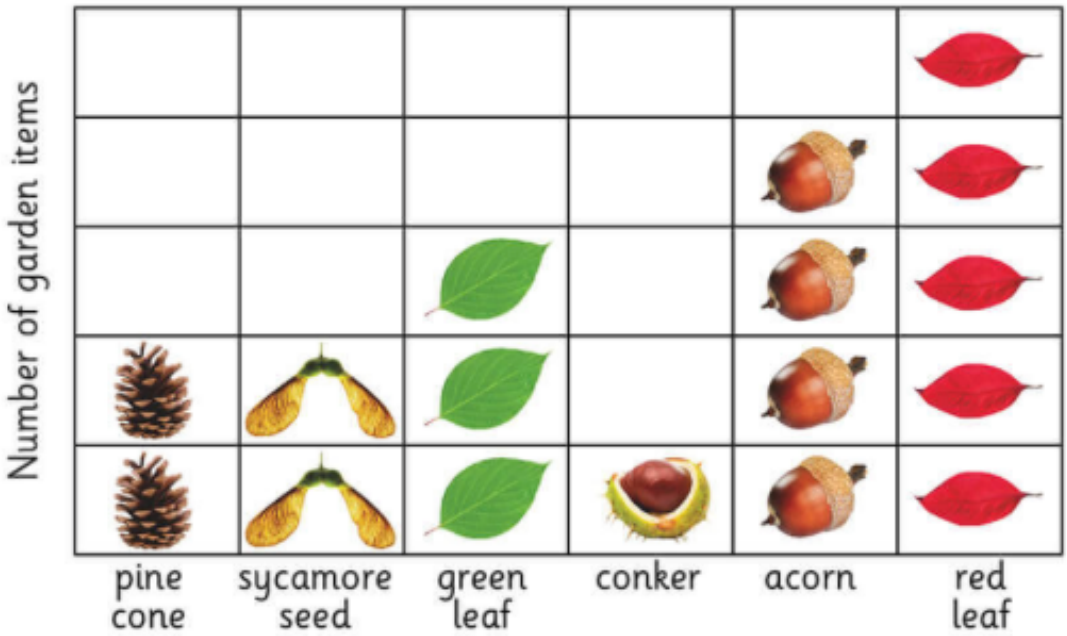

A How many?

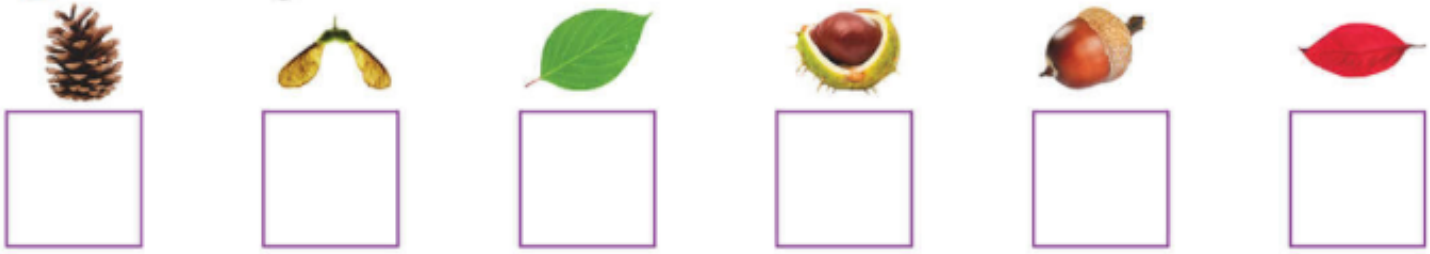

Create activity

B **More** or **fewer**?

There are _____ 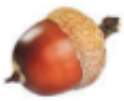 than 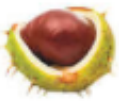 .

There are _____ 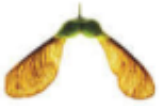 than 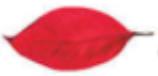 .

Try This!

There is ☐ more 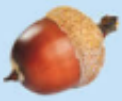 than 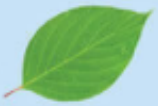 .

There are ☐ more 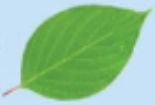 than 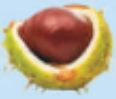 .

There are ☐ fewer 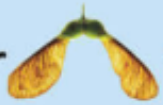 than 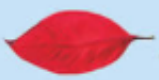 .